GENERAL DESCRIPTION OF SCORING GUIDELINES FOR MATHEMATICS OPEN-ENDED QUESTIONS

4 – The response demonstrates a *thorough* understanding of the mathematical concepts and procedures required by the task.

The response provides correct answer(s) with clear and complete mathematical procedures shown and a correct explanation, as required by the task. The response may contain a minor "blemish" or omission in work or explanation that does not detract from demonstrating a *thorough* understanding.

3 – The response demonstrates a *general* understanding of the mathematical concepts and procedures required by the task.

The response and explanation (as required by the task) are mostly complete and correct. The response may have minor errors or omissions that do not detract from demonstrating a *general* understanding.

2 – The response demonstrates a *partial* understanding of the mathematical concepts and procedures required by the task.

The response is somewhat correct with a *partial* understanding of the required mathematical concepts and/or procedures demonstrated and/or explained. The response may contain some work that is incomplete or unclear.

1 – The response demonstrates a *minimal* understanding of the mathematical concepts and procedures required by the task.

The response is marginally correct with a *minimal* understanding of the required mathematical concepts and/or procedures demonstrated and/or explained. The response may contain work that is undeveloped and rudimentary in nature.

0 – The response has no correct answer and *insufficient* evidence to demonstrate any understanding of the mathematical concepts and procedures required by the task for that grade level.

The response may show only information copied from the question.

Special Categories within zero reported separately:

BLK (blank).....Blank, entirely erased, or written refusal to respond
OT .....Off task
LOE.....Response in a language other than English
IL.....Illegible

Copyright © 2025 by the Pennsylvania Department of Education.

Formulas that you may need on this test are found below.
You may refer back to this page at any time during the mathematics test.

2025
Grade 6

Triangle

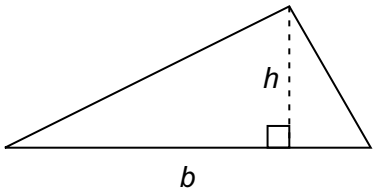

$A = \frac{1}{2}bh$

Rectangle

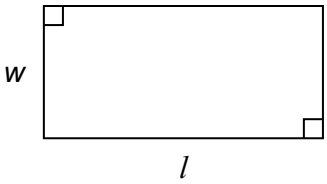

$A = lw$

Square

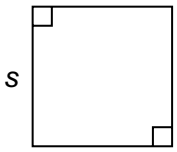

$A = s^2$

Parallelogram

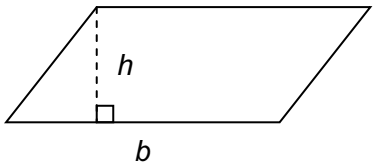

$A = bh$

Trapezoid

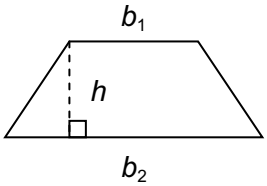

$A = \frac{1}{2}h(b_1 + b_2)$

Rectangular Prism

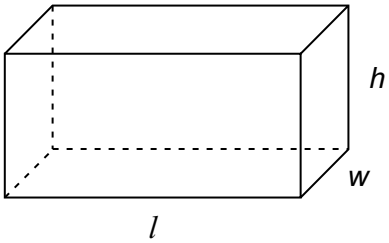

$V = lwh$ $SA = 2lw + 2lh + 2wh$

Cube

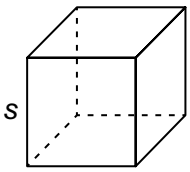

$V = s \cdot s \cdot s$ $SA = 6s^2$

Triangular Prism

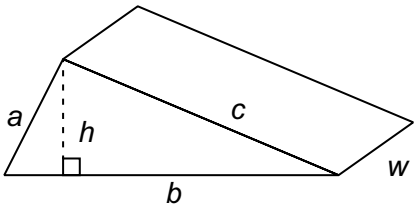

$SA = bh + aw + bw + cw$

Copyright © 2025 by the Pennsylvania Department of Education.